Major, minor and Perfect Intervals

(ascending and descending)

Fill in the chart with the correct answers. Use accidentals when needed.

The first note:	Identify the interval:	The second note is:
1.	M2	
2.	P4	
3.	P5	
4.	m2	
5.	P8	
6.	M6	
7.	m3	
8.	M7	
9.	M2	
10.	m6	

© Copyright 1996 by TCW Resources